ANGLES NULS, AIGUS, DROITS, OBTUS ET PLATS

Figure clé	Nom	Mesure
	.....	.....
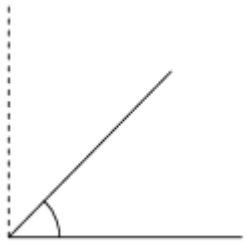	.....	.....
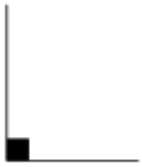	.....	.....
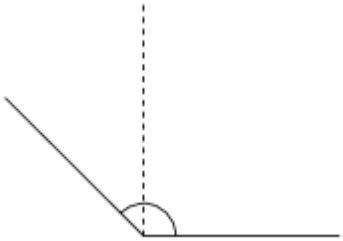	.....	.....
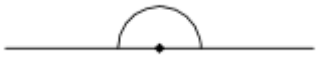	.....	.....

- **A vous de jouer :** Pour chacun des angles ci-dessous, indiquez s'il s'agit d'un angle aigu, droit ou obtus.

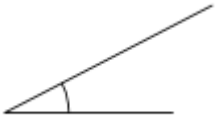

.....

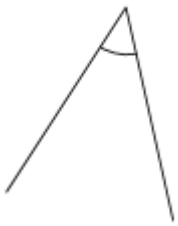

.....

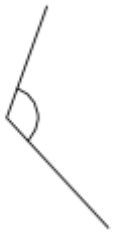

.....

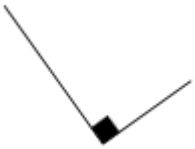

.....

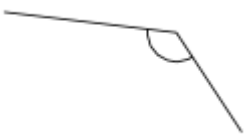

.....

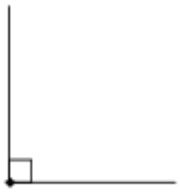

.....

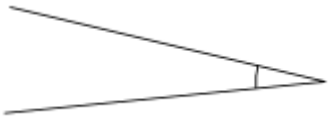

.....

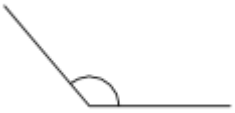

.....